S.No. : 02 IG_CE_130619

Engineering Mechanics

MADE EASY
India's Best Institute for IES, GATE & PSUs

Delhi | Noida | Bhopal | Hyderabad | Jaipur | Lucknow | Indore | Pune | Bhubaneswar | Kolkata | Patna

Web: www.madeeasy.in | **E-mail:** info@madeeasy.in | **Ph:** 011-45124612

CLASS TEST 2019-2020

CIVIL ENGINEERING

Date of Test : 13/06/2019

ANSWER KEY ➤ Engineering Mechanics

1.	(b)	7.	(c)	13.	(c)	19.	(c)	25.	(a)
2.	(c)	8.	(a)	14.	(c)	20.	(d)	26.	(a)
3.	(a)	9.	(d)	15.	(c)	21.	(a)	27.	(d)
4.	(a)	10.	(c)	16.	(b)	22.	(c)	28.	(c)
5.	(c)	11.	(d)	17.	(c)	23.	(b)	29.	(a)
6.	(c)	12.	(a)	18.	(d)	24.	(a)	30.	(c)

DETAILED EXPLANATIONS

1. (b)

$$e = \frac{\text{Velocity of separation}}{\text{Velocity of approach}}$$

For perfectly elastic body, $e = 1$ and no dissipation of energy occurs.

2. (c)

$$\theta = \omega_0 t + \frac{1}{2}\alpha t^2$$

$$\omega_0 = 0$$

$$\theta = \frac{1}{2} \times 2 \times 10^2 = 100 \text{ rad}$$

$\therefore$ Number of revolutions $= \dfrac{100}{2\pi} = 15.92$

3. (a)

During inelatic collision, only linear momentum is conserved.

4. (a)

Change in the stored energy of rubber band = $F\,dx$

$\Rightarrow$ $dE = 300x^2 dx$

Integrating, $\displaystyle\int_0^E dE = \int_0^{0.1} 300x^2\, dx$

$\Rightarrow$ $E = 300 \times \left.\dfrac{x^3}{3}\right|_0^{0.1} = 0.1$ Joule

5. (c)

$$I = mk^2 = 50(0.180)^2 = 1.62 \text{ kg.m}^2$$

$$M = I\alpha$$

$$3.5 = (1.62)\,\alpha$$

$\Rightarrow$ $\alpha = 2.1605 \text{ rad/s}^2$ (deceleration)

$$\omega_0 = \frac{2\pi N}{60} = \frac{2\pi(3600)}{60} = 120\pi \text{ rad/s}$$

$$\omega^2 = \omega_0^2 + 2\alpha\theta \quad \text{or} \quad 0 = (120\pi)^2 - 2 \times 2.1605 \times \theta$$

$\therefore$ $\theta = 32.891 \times 10^3$ rad

Number of revolutions $= \dfrac{\theta}{2\pi} = \dfrac{32.891 \times 10^3}{2 \times 3.14} = 5234.77$

© Copyright: MADE EASY

6. (c)

$$\text{Kinetic energy, } KE = \frac{1}{2}I\omega^2$$

$$I = \frac{mr^2}{2} = \frac{20\times(0.2)^2}{2} = 0.4 \text{ kgm}^2$$

$$\omega = \frac{2\pi N}{60} = \frac{2\times\pi\times 600}{60} = 62.83 \text{ rad/sec}$$

$$\therefore \quad KE = \frac{1}{2}\times 0.4\times(62.83)^2 \simeq 790 \text{ Joules}$$

7. (c)

$$F = 100\sqrt{2^2+3^2+(3.464)^2} \simeq 500 \text{ N}$$

$$\cos\alpha = \frac{200}{500} = 0.4$$

$$\alpha = \cos^{-1} 0.4 = 66.42°$$

8. (a)

$$P = \frac{W}{R}\cdot\mu$$

where, P = Rolling resistance, R = Radius of wheel, W = Weight of freight car

Coefficient of rolling resistance,

$$\mu = \frac{PR}{W} = \frac{30\times 750}{1000000} = 0.0225 \text{ mm} = 22.5\times 10^{-3} \text{ mm}$$

9. (d)

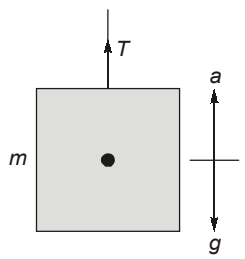

$T = m(a + g) = 400(3 + 10) = 5200$ N

10. (c)

Let, S be the distance by which a pile will move under a single blow of hammer.

Work done by hammer = Work done by the ground resistance

$$\frac{1}{2}(12+4)V^2 = 200\times S$$

$$\Rightarrow \quad 8\times 4^2 = 200\times S$$

$$\Rightarrow \quad 128 = 200\times S$$

$$\Rightarrow \quad S = 0.64 \text{ m}$$

© Copyright: MADE EASY

12. (a)

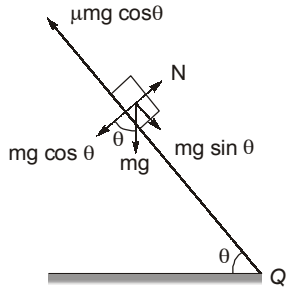

From Newton's second law

$$mg\sin\theta - \mu mg\cos\theta = ma$$

$$\therefore \quad a = g(\sin\theta - \mu\cos\theta)$$

$$\Rightarrow \quad a = g\cos\theta(\tan\theta - \mu)$$

Now, $$s = ut + \frac{1}{2}at^2$$

$$\Rightarrow \quad s = 0 + \frac{1}{2}g\cos\theta(\tan\theta - \mu)\cdot t^2$$

$$\therefore \quad t = \sqrt{\frac{2s}{g\cos\theta(\tan\theta - \mu)}}$$

13. (c)

$$\omega = 12 + 9t - 3t^2$$

$$\frac{d\omega}{dt} = 9 - 6t = 0$$

$$\Rightarrow \quad t = 1.5\text{s}$$

$$\frac{d^2\omega}{dt^2} = -6 < 0$$

Hence, at $t = 1.5$ sec maximum value of angular velocity will occur

$$\therefore \quad \omega_{max} = 12 + 9 \times 1.5 - 3 \times 1.5^2$$

$$= 12 + 13.5 - 6.75$$

$$= 18.75 \text{ rad/s}$$

14. (c)

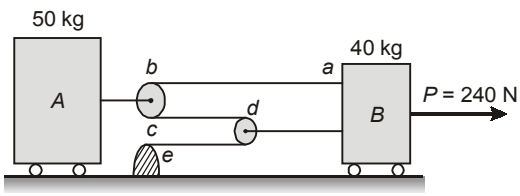

As given, acceleration $a_A = 1.5\, a_B$

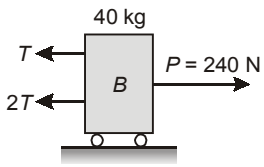

For block *B*:

© Copyright: MADE EASY

$$\Sigma F = \text{Mass} \times \text{Acceleration}$$

$$240 - 3T = 40\, a_B \quad \text{...(i)}$$

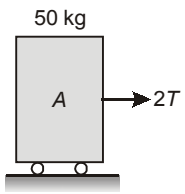

For block *A*:

$\Rightarrow$ $$\Sigma F = \text{Mass} \times \text{Acceleration}$$

$\Rightarrow$ $$2T = 50\, a_A \quad \text{...(ii)}$$

$\Rightarrow$ $$2T = 50 \times 1.5\, a_B$$

$\Rightarrow$ $$2T = 75\, a_B \quad \text{...(iii)}$$

Using equation (i) and (iii), we get

$\Rightarrow$ $$240 - 1.5 \times 75\, a_B = 40\, a_B$$

$\Rightarrow$ $$152.5\, a_B = 240$$

$\therefore$ $$a_B = 1.57 \text{ m/s}^2$$

15. (c)

Let the shortest distance between ships will occur at time thereafter the ship *A* passes point *O*.

The distance of ship *A* from *O* = 20 *t*

The distance of ship *B* from *O* = 20 (2 – *t*)

The distance between ships

$$D = \sqrt{(20t)^2 + \{20(2-t)\}^2}$$

For shortest distance

$$\frac{dD}{dt} = 0 \quad \text{or} \quad \frac{d(D^2)}{dt} = 0$$

$$2 \times 20t - 20(2-t) \times 2 = 0$$

$$t = 1 \text{ hrs}$$

Shortest distance = $20\sqrt{2}$ km

16. (b)

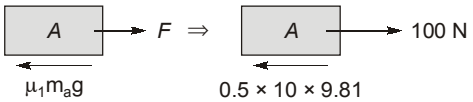

Free body diagram of *A*:

Writing equation of motion for A.

$$100 - 0.5 \times 10 \times 9.81 = 10a$$

$\Rightarrow$ $$a = 5.095 \text{ m/s}^2$$

© Copyright: MADE EASY

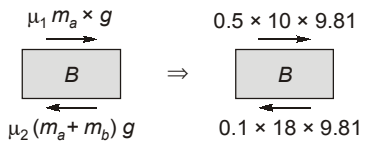

Free body diagram of B:

Writing equation of motion for B.

$$49.05 - 17.658 = 8\,a$$

$$\Rightarrow \quad a = 3.924 \text{ m/s}^2$$

After 0.1s,

$$V_A = U_a + a_a t.$$

$$V_A = 0 + 5.095 \times 0.1$$

$$V_A = 0.5095 \text{ m/s}$$

Similarly,

$$V_B = 0 + 3.924 \times 0.1$$

$$V_B = 0.3924 \text{ m/s}$$

$\therefore$ Relative velocity of A w.r.t. B $= V_A - V_B$

$$= 0.5095 - 0.3924 \simeq 0.12 \text{ m/s}$$

17. (c)

$$5g(2.1) = \frac{1}{2} \times 5 \times V^2 + \frac{1}{2} k\delta^2 \qquad [\because \; k = 10000 \text{ N/m}]$$

$$\Rightarrow \quad 10.5g = 2.5V^2 + \frac{1}{2} \times 10000 \times (0.1)^2$$

$$\Rightarrow \quad 10.5 \times 9.81 = 2.5\,V^2 + 50$$

$$\Rightarrow \quad V^2 = 21.202$$

$$\therefore \quad V = 4.6 \text{ m/s}$$

18. (d)

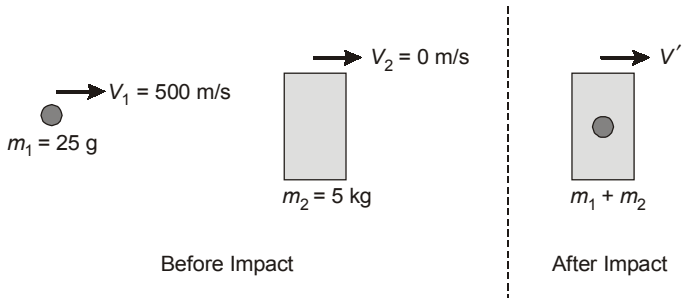

$$V' = \frac{0.025 \times 500}{5 + 0.025} = \frac{12.5}{5.025} = 2.488 \text{ m/s}$$

Change in kinetic energy,

$$\Delta KE = \frac{1}{2} \times 0.025 \times 500^2 - \frac{1}{2} \times 5.025 \times 2.488^2$$

$$= 3125 - 15.55 = 3109.45 \text{ J}$$

© Copyright: MADE EASY

$$\text{Percentage of energy lost} = \frac{3109.45}{3125} \times 100 = 99.5\%$$

19. (c)

Coefficient of restitution,

$$e = -\frac{\Delta V}{\Delta u} = -\frac{v_2 - v_1}{u_2 - u_1}$$

here,

$$u_2 = 0,$$
$$v_2 = 0$$

$$e = \frac{v_1}{u_1}$$

$$v^2 - u^2 = 2\,ah$$

when ball is dropped from height,

$$u = 0$$

Let final velocity is u_1

$$u_1^2 = 2ah_1$$
$$v_1^2 = 2ah_2$$

$$e^2 = \left(\frac{v_1}{u_1}\right)^2 = \frac{h_2}{h_1}$$

$$\therefore \quad h_2 = h_1 \times e^2 = 0.36 \text{ m}$$

20. (d)

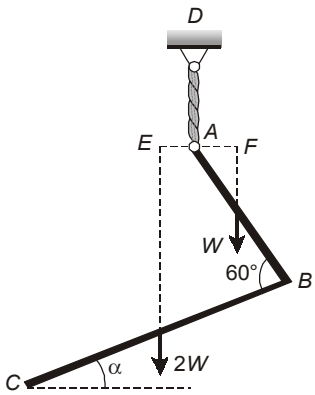

Considering both bars together as a free body, we see that they are in equilibrium under the action of three parallel forces i.e. weights W and $2W$ and the vertical reaction exerted by the string AD.

For equilibrium condition,

$$\Sigma M_A = 0$$

$$\Rightarrow \quad 2W \times AE - W \times AF = 0$$

$$\therefore \quad AF = 2AE \qquad \text{...(i)}$$

Now, from the geometry of the system,

$$AF = \frac{L}{2}\cos(60° - \alpha) \qquad \text{...(ii)}$$

© Copyright: MADE EASY

and $AE = (L\cos\alpha - L\cos(60° - \alpha))$ ...(iii)

From equations (i), (ii) and (iii), we get

$$\frac{L}{2}\cos(60° - \alpha) = 2(L\cos\alpha - L\cos(60° - \alpha))$$

$$\tan\alpha = \frac{\sqrt{3}}{5}$$

$$\alpha = 19.11°$$

21. (a)

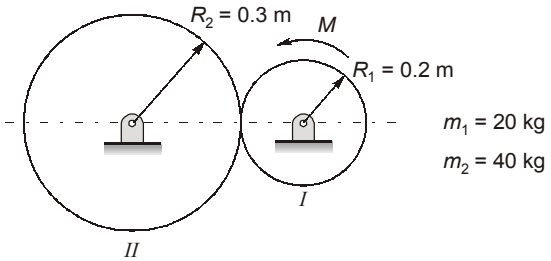

Moment of inertia, $I_2 = \frac{m_1R_1^2}{2} = \frac{20 \times 0.2^2}{2} = 0.4 \text{ kgm}^2$

$$I_2 = \frac{m_2R_2^2}{2} = \frac{40 \times 0.3^2}{2} = 1.8 \text{ kgm}^2$$

A force of friction F acts between disc I and II which drives disc II.

$$F \times R_2 = I_2\alpha_2 \quad ...(1)$$

$$R_1\alpha_1 = R_2\alpha_2$$

$$\Rightarrow \quad 0.2 \times 8.33 = 0.3 \times \alpha_2$$

$$\alpha_2 = 5.55 \text{ m/s}^2$$

Put α_2 value in (1)

We get $F = 33.32$ N

$$M - FR_1 = I_1\alpha_1$$

$$\Rightarrow \quad M - 33.32 \times 0.2 = 0.4 \times 8.33$$

$$M = 9.996 \simeq 10 \text{ Nm}$$

22. (c)

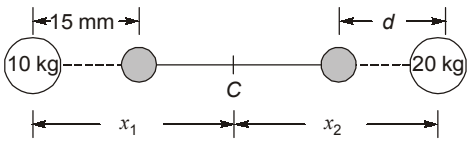

To keep centre of mass at C

$$m_1x_1 = m_2x_2 \quad \rightarrow \quad (\text{Let } 10 \text{ kg} = m_1,\ 20 \text{ kg} = m_2)$$

© Copyright: MADE EASY

and $$m_1(x_1 - 15) = m_2(x_2 - d)$$
$$15\, m_1 = m_2 d$$
$$d = \frac{15 \times 10}{20} = 7.5 \text{ mm}$$

23. (b)

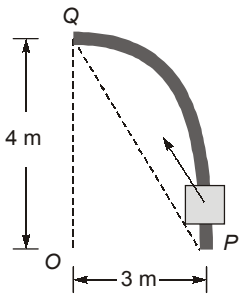

$$\text{Change in Kinetic Energy} = \text{Total work done} = W_{18} + W_{mg}$$
$$= F.S. - mg \times s'$$
$$= 18 \times PQ - 1 \times 10 \times OQ$$
$$= 18 \times 5 - 10 \times 4 \qquad \left[PQ = \sqrt{4^2 + 3^2} = 5\text{m}\right]$$
$$= 50 \text{ J}$$

Change in kinetic energy is positive hence increase in kinetic energy is 50 J.

24. (a)

Since no external torque has acted, angular momentum will be conserved.

Applying conservation of angular momentum,

$$\therefore \quad I\omega = I'\omega'$$
$$MR^2 \times \omega = (MR^2 + 2mR^2)\omega'$$
$$5 \times (0.2)^2 \times 10 = [5 \times (0.2)^2 + 2 \times 0.5 \times (0.2)^2]\omega'$$
$$\Rightarrow \quad \omega' = 8.333 \text{ rad s}^{-1}$$

25. (a)

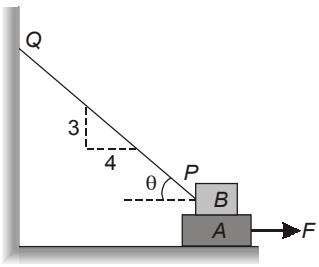

$$\tan\theta = \frac{3}{4}$$

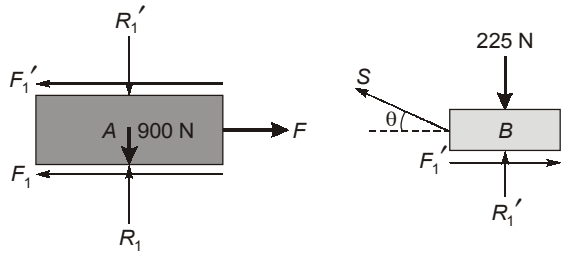

The free body diagrams of the blocks are shown below.

© Copyright: MADE EASY

$$F_1 = \mu R_1 \text{ and } F_1' = \mu R_1' \quad \text{...(i)}$$

From equilibrium of block A,

$$F - F_1 - F_1' = 0 \quad \text{...(ii)}$$

and $$R_1 - W_1 - R_1' = 0 \quad \text{...(iii)}$$

$$\Rightarrow \quad R_1 = \frac{F_1}{\mu} = W_1 + \frac{F_1'}{\mu} \quad \text{...(iv)}$$

From the equilibrium of block B,

$$F_1' - S\cos\theta = 0 \quad \text{...(v)}$$

and $$R_1' + S\sin\theta - W_2 = 0 \quad \text{...(vi)}$$

$$\Rightarrow \quad F_1' = \frac{W_2}{1/\mu + \tan\theta} \quad \text{...(vii)}$$

From equations (ii), (iv) and (vii), we get

$$F = \mu W_1 + \frac{2W_2}{\frac{1}{\mu} + \tan\theta} = 0.3 \times 900 + \frac{2 \times 225}{\frac{1}{0.3} + \frac{3}{4}} = 380.2\text{N}$$

26. (a)

$$x = 10 \sin 2t + 15 \cos 2t + 100$$

$$v = \frac{dx}{dt} = 20 \cos 2t - 30 \sin 2t$$

$$a = \frac{dv}{dt} = -40 \sin 2t - 60 \cos 2t \quad \text{...(i)}$$

For a_{max}, $$\frac{da}{dt} = 0$$

$$\Rightarrow \quad -80 \cos 2t + 120 \sin 2t = 0$$

$$\tan 2t = \frac{2}{3}$$

$$\Rightarrow \quad 2t = 33.69$$

Now using equation (i), we get

$$a_{max} = -40 \sin (33.69) - 60 \times \cos (33.69) = -72.11 \text{ mm/s}^2$$

© Copyright: MADE EASY

27. (d)

$$I = -2\hat{i} - \hat{j} + \hat{k}$$

$$r = 2\hat{i} - 3\hat{j} + \hat{k}$$

$$\text{Angular momentum} = H = r \times I$$

$$= \left(2\hat{i} - 3\hat{j} + \hat{k}\right) \times \left(-2\hat{i} - \hat{j} + \hat{k}\right) = \begin{vmatrix} \hat{i} & \hat{j} & \hat{k} \\ 2 & -3 & 2 \\ -2 & -1 & 1 \end{vmatrix}$$

$$= \hat{i}(-3+2) - \hat{j}(2+4) + \hat{k}(-2-6)$$

$$= \hat{i}(-1) - 6\hat{j} - 8\hat{k} = -\hat{i} - 6\hat{j} - 8\hat{k}$$

$$|H| = \sqrt{1^2 + 6^2 + 8^2} = 10.01 \text{ kg m}^2/\text{s} \simeq 10 \text{ kg m}^2/\text{s}$$

28. (c)

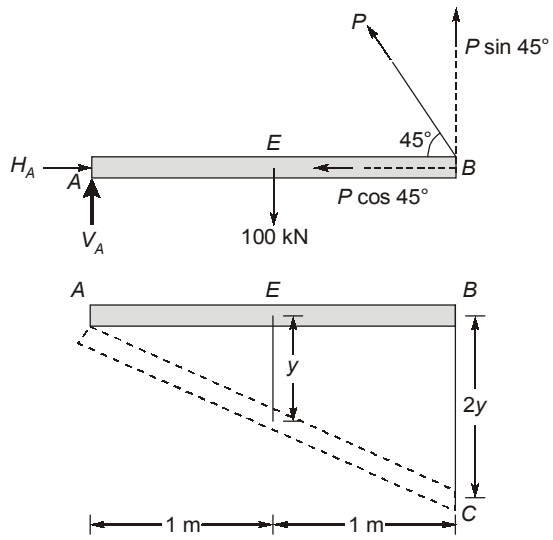

Free body diagram of beam *AB*,

Now using the principle of virtual work done, if C.G. of beam *AB* shifts by an amount '*y*' then end *B* must shift by '2*y*' (using similar triangles).

$$\therefore \quad 100 \times y - P\sin 45° \times 2y = 0$$

$$\Rightarrow \quad P = 70.71 \text{ kN}$$

29. (a)

Considering velocities to the right as positive,

$$\text{The initial momentum of the system} = \frac{W+w}{g} v_0$$

$$\text{The final momentum of the car} = \frac{W}{g}(v_0 + \Delta v)$$

© Copyright: MADE EASY

The final momentum of the man = $\frac{w}{g}(v_0 + \Delta v - u)$

Since no external forces act on the system, the law of conservation of momentum gives,

$$\frac{W+w}{g}v_0 = \frac{W}{g}(v_0 + \Delta v) + \frac{w}{g}(v_0 + \Delta v - u)$$

$$\Rightarrow \quad W\Delta v - wu + w\Delta v = 0$$

$$\therefore \quad \Delta v = \frac{wu}{W+w}$$

30. (c)

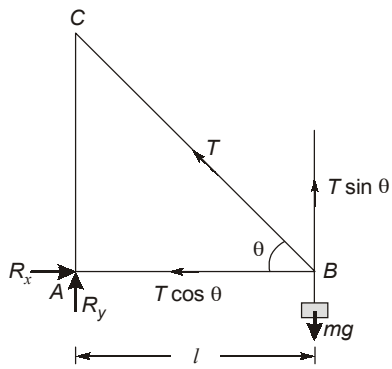

$$T\sin\theta + R_y = mg$$
$$T\cos\theta = R_x$$

Now, $\tan\theta = \frac{125}{275}$

$$\theta = 24.44°$$

Taking moments about A,

$$l \times T\sin\theta = l \times mg$$

$$\Rightarrow \quad T = \frac{35 \times 9.81}{\sin 24.44°} = 829.87 \text{ N}$$

■■■■

© Copyright: MADE EASY